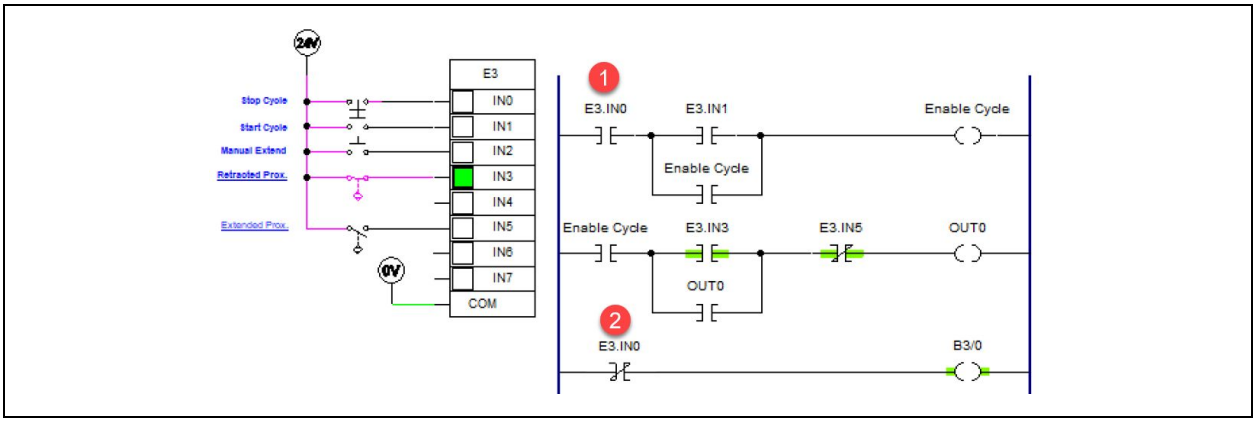

1.

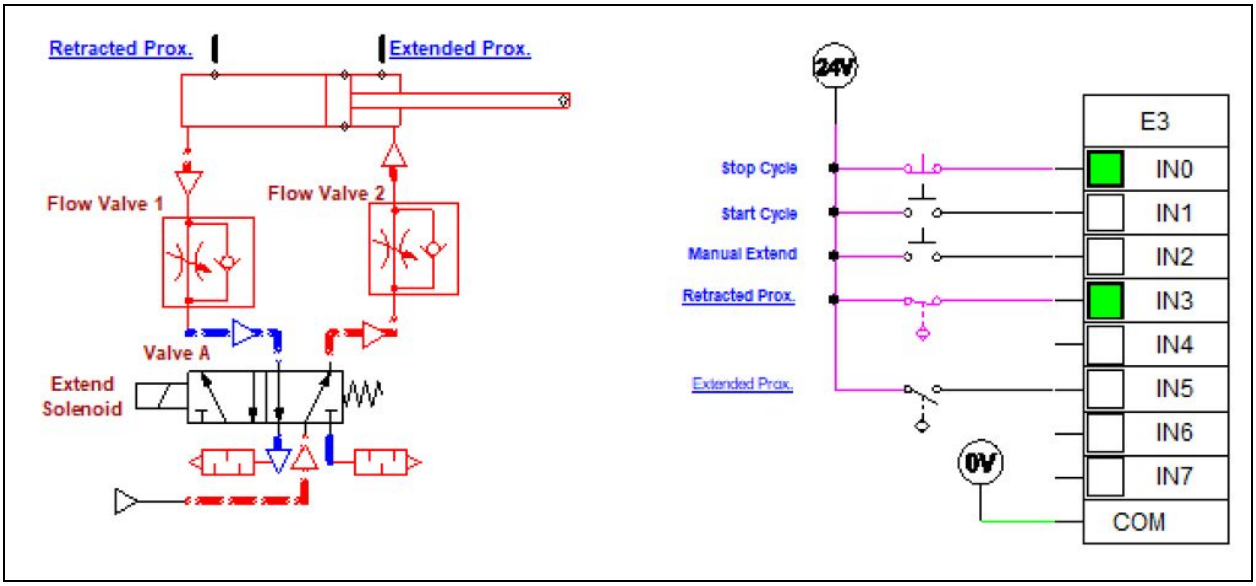

With the Stop Cycle push button activated, which one of the contacts marked with a number will have a highlight? (PQ3_13)

a. 1
b. 2
c. Both 1 and 2 are highlighted
d. Neither 1 nor 2 will be highlighted

9.

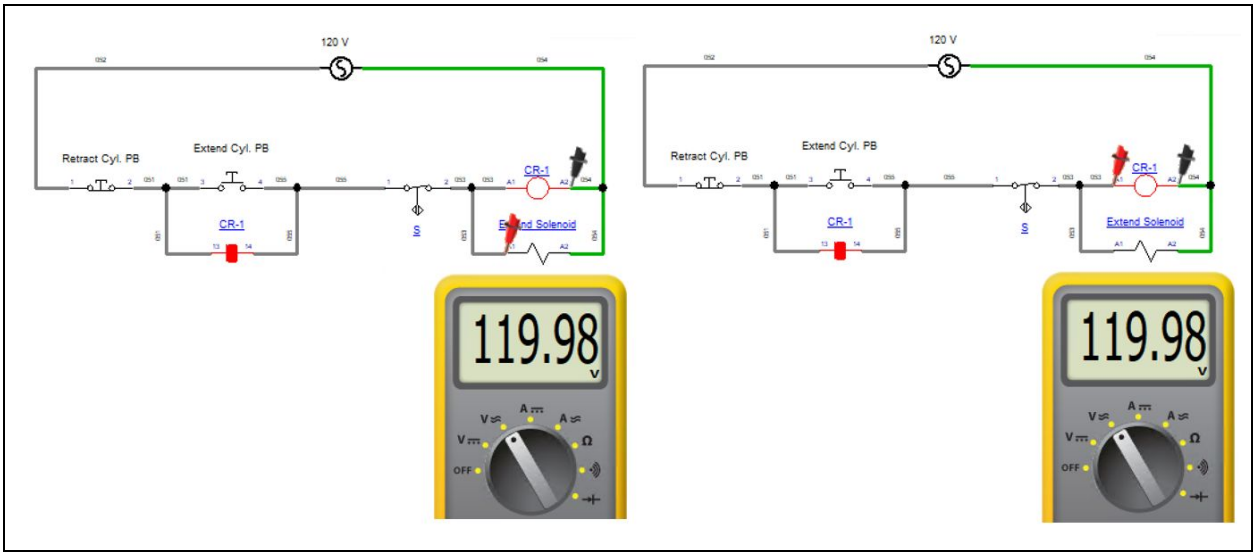

Based on the input indicator lights on the PLC input module, what would be the position of the cylinder rod for the pneumatic circuit? (QP4_9)

a. Fully retracted
b. Fully extended
c. Retracting, but not fully retracted
d. Extending, but not fully extended

3.

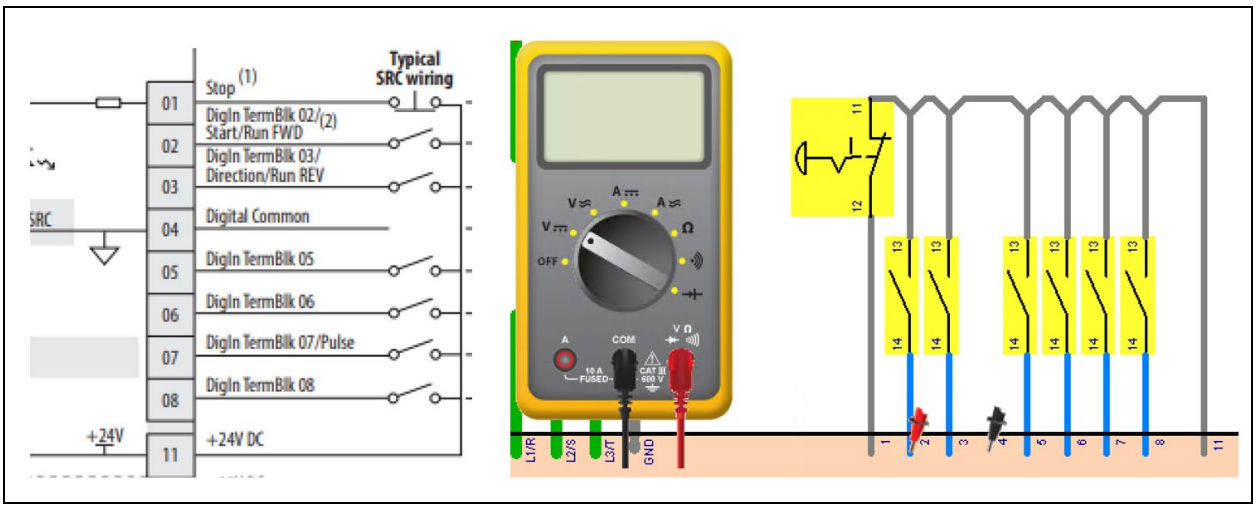

The Extend Solenoid is not shifting the pneumatic valve. What could be wrong based on the readings of the two meters?

a. The CR-1 coil is open
b. The Extend Solenoid coil is open
c. The proximity switch is faulty and will not pass current flow
d. The hold-in contact (CR-1 is faulty)

4.

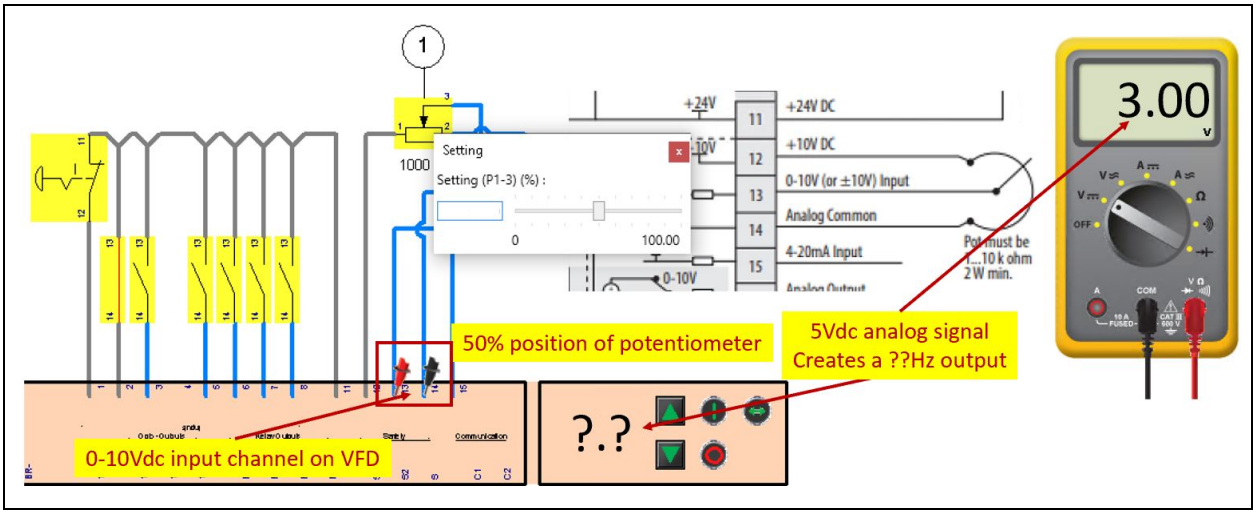

What voltage should the multimeter read in this illustration (the meter probes are on terminals 2 & 4)?

a. 0 V
b. 24 Vdc
c. 162 Vdc
d. 400 Vdc

5.

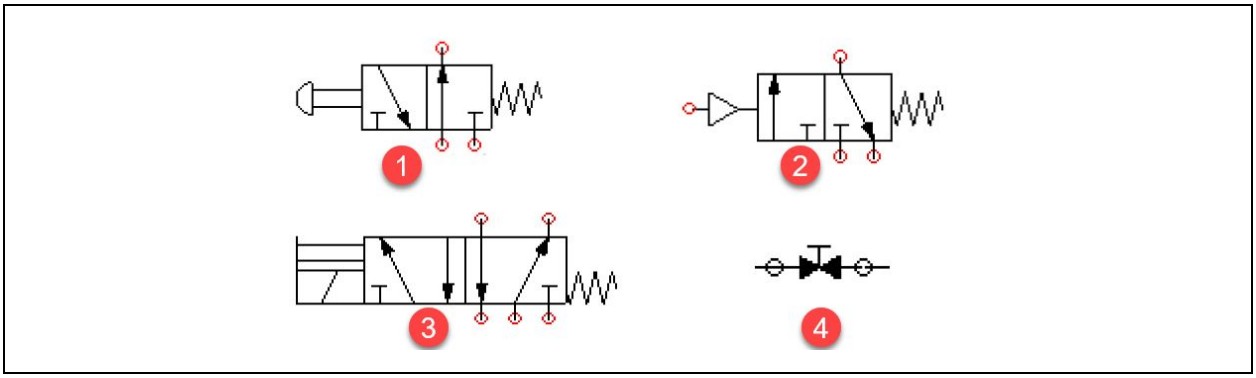

What will be the output frequency on this VFD, if 3 Vdc is on the analog input channel?
   a. 20 Hz
   b. 18 Hz
   c. 12 Hz
   d. 24 Hz

6.

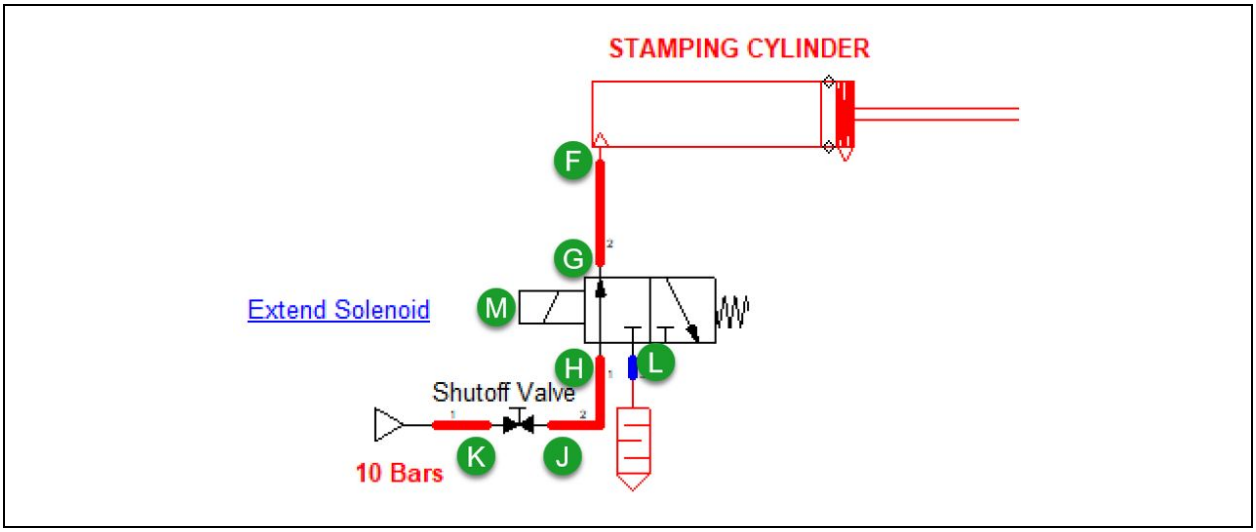

The valve marked with a “2” would be termed a:
   a. Normally-open valve
   b. Normally-closed valve
   c. Shuttle valve
   d. Flow control valve

7. What should be the air pressure measured at the port marked with a "G"?
   a. 0 psi
   b. 73 psi
   c. 145 psi
   d. None of the listed options